| scheda 1 | NOME ..... CLASSE ..... |
|---|---|

# LA PESCA DEI NUMERI

**1.** SCRIVI IL NUMERO PRECEDENTE E IL SUCCESSIVO.
SEGUI L'ESEMPIO.

| precedente | | successivo |
|---|---|---|
| 7 | 8 | 9 |
| ..... | 5 | ..... |
| ..... | 2 | ..... |
| ..... | 7 | ..... |
| ..... | 2 | ..... |
| ..... | 3 | ..... |
| ..... | 8 | ..... |
| ..... | 6 | ..... |

| precedente | | successivo |
|---|---|---|
| ..... | 6 | ..... |
| ..... | 7 | ..... |
| ..... | 8 | ..... |
| ..... | 3 | ..... |
| ..... | 1 | ..... |
| ..... | 5 | ..... |
| ..... | 4 | ..... |
| ..... | 7 | ..... |

© PEARSON ITALIA