scheda **5a**

NOME ..... **CLASSE** .....

NEL TEMPO

1.

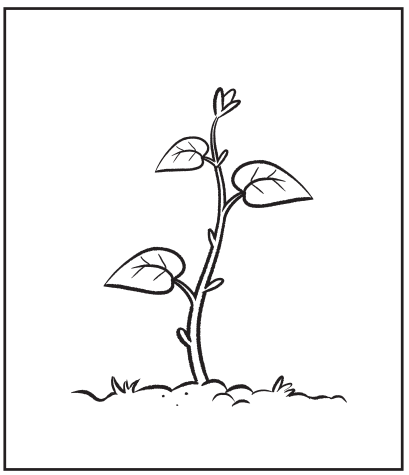

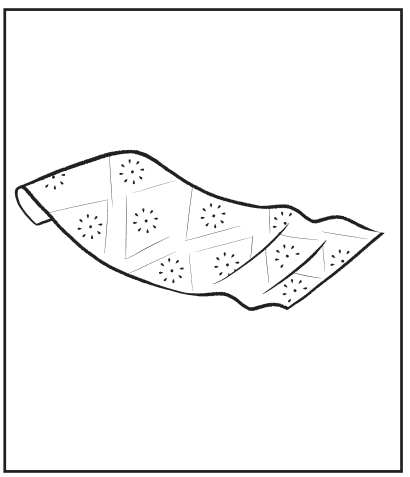

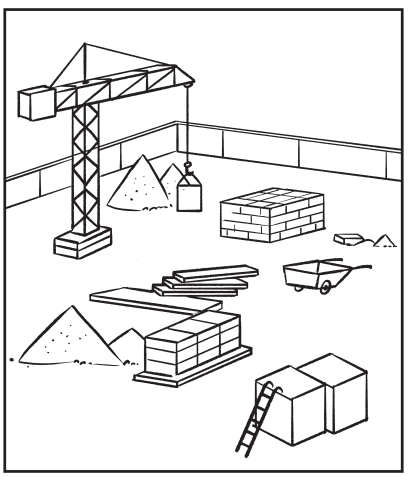

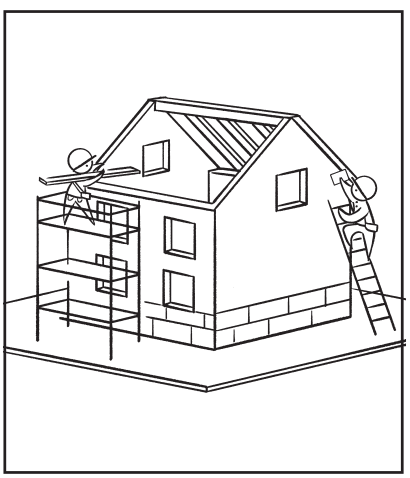

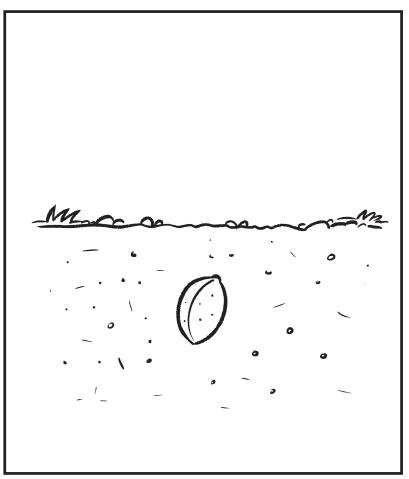

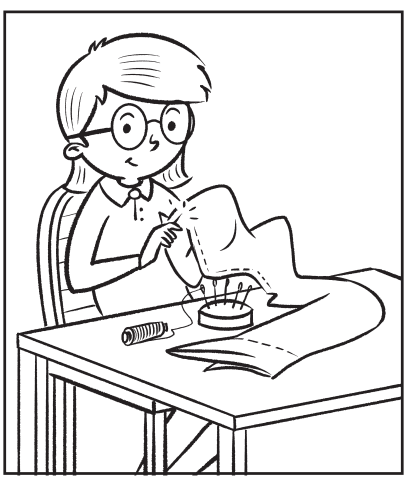

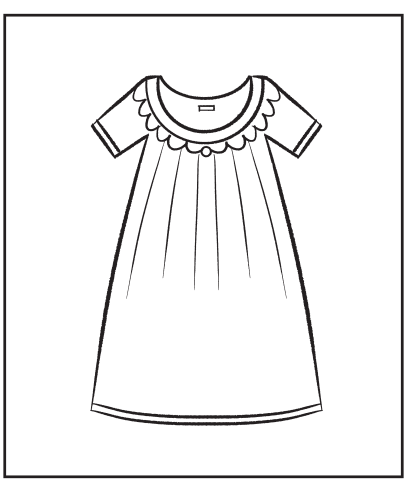

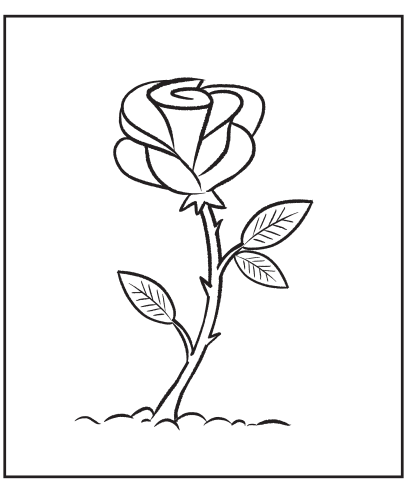

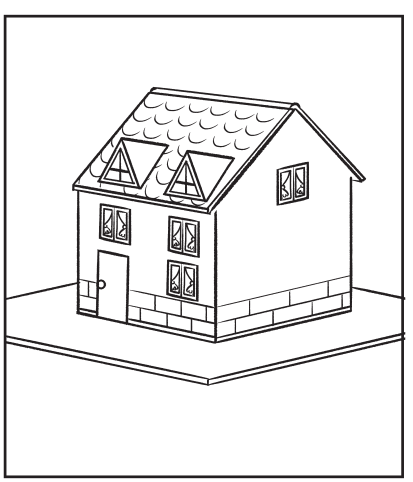

RITAGLIA LUNGO LE LINEE E INCOLLA LE IMMAGINI AL POSTO GIUSTO NELLA TABELLA.

© PEARSON ITALIA

scheda
5b

NOME ..... **CLASSE** .....

PASSATO	PRESENTE	FUTURO

© PEARSON ITALIA